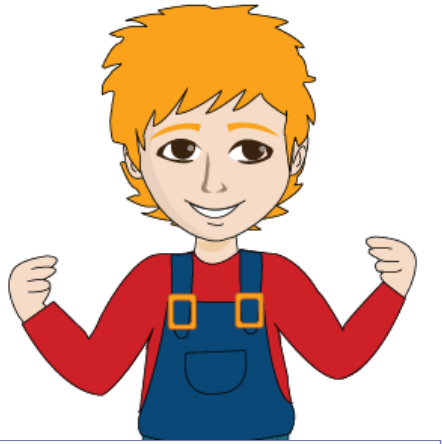

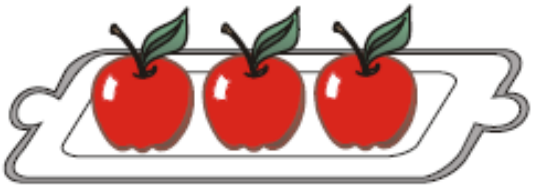

Која девојчица је правилно записала број?

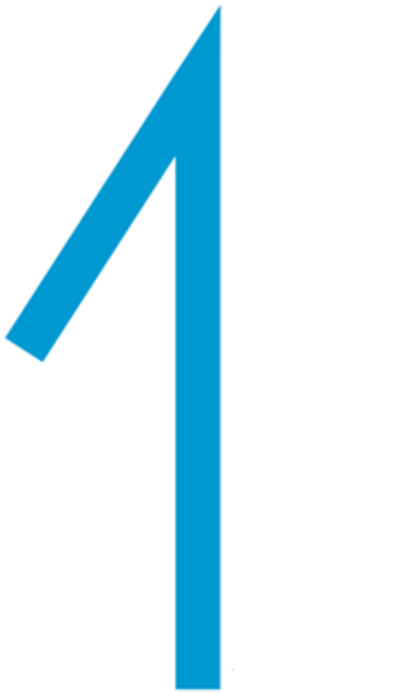

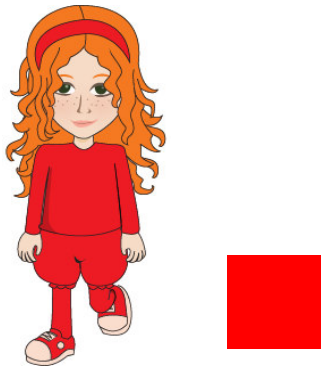

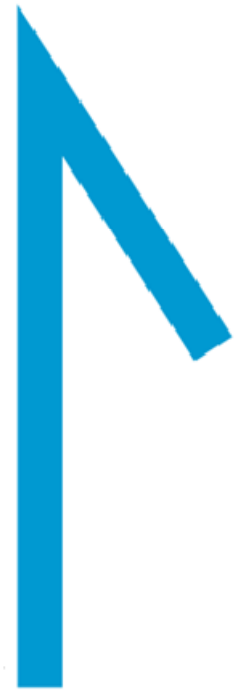

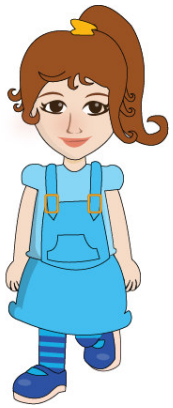

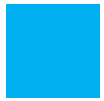

Која девојчица је правилно записала број?

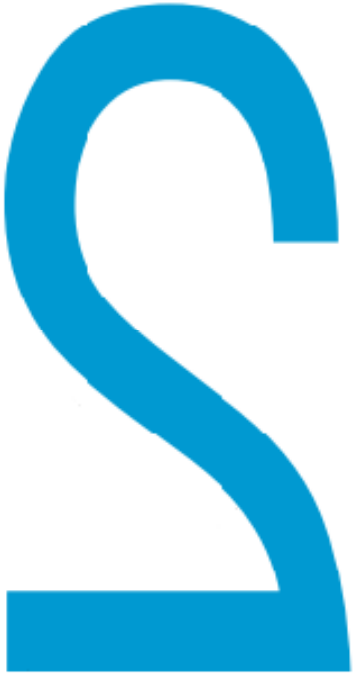

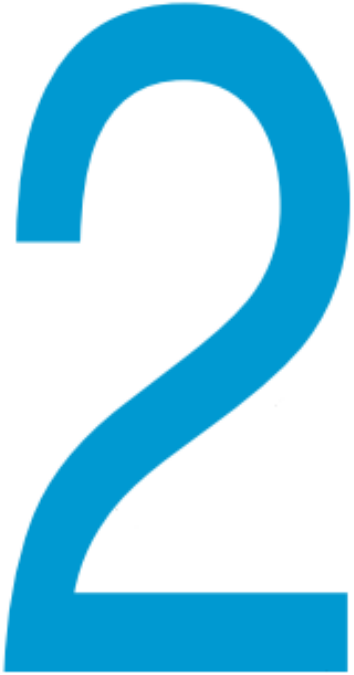

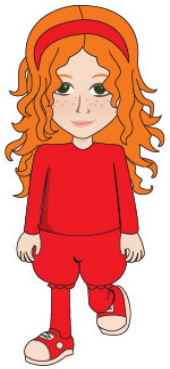

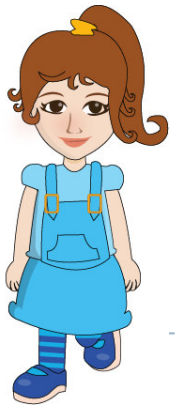

Која девојчица је правилно записала број?

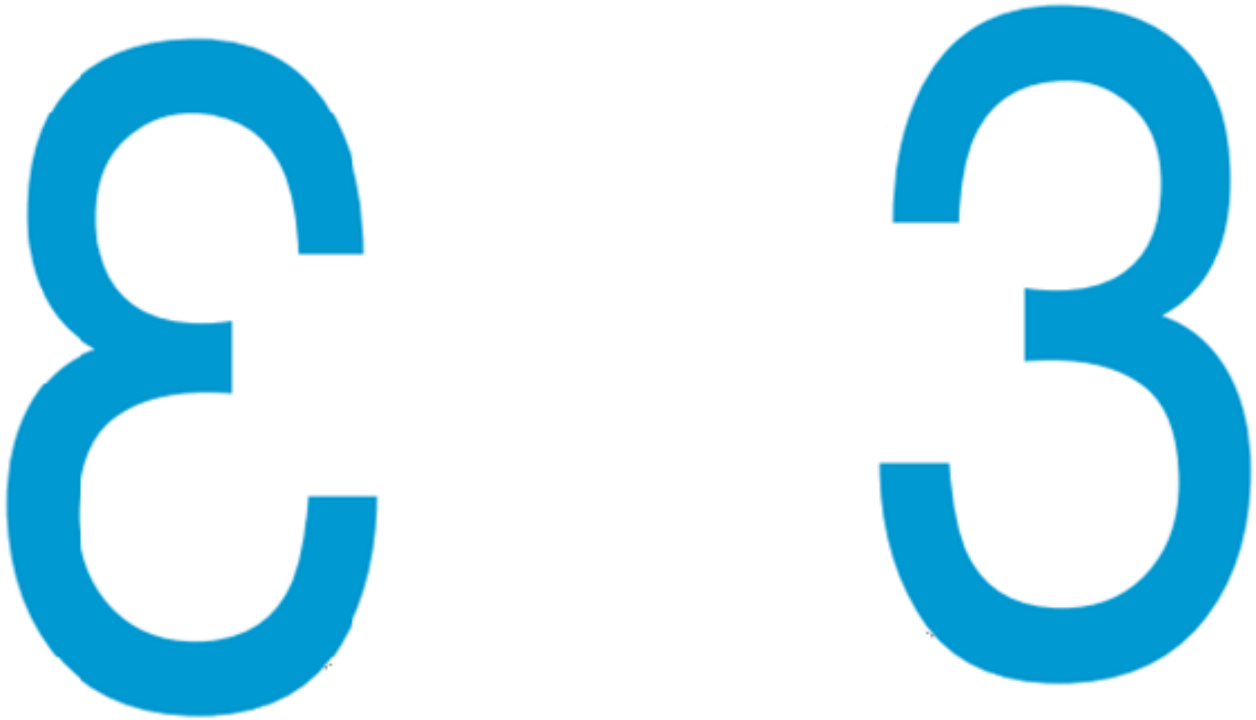

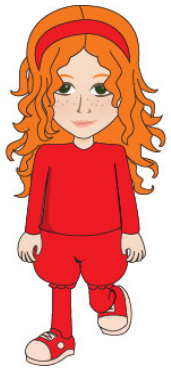

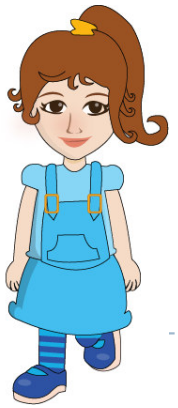

Која девојчица је правилно записала број?

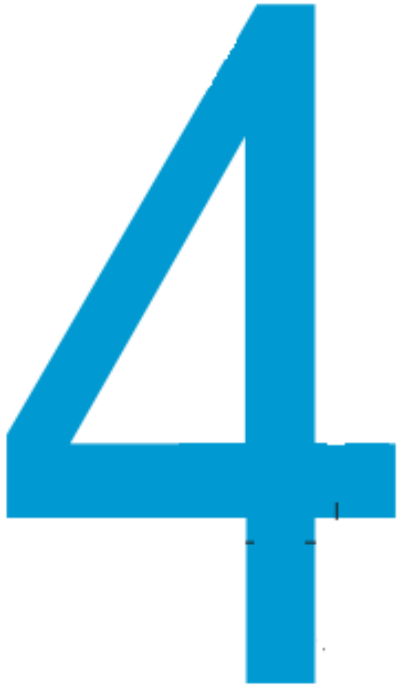

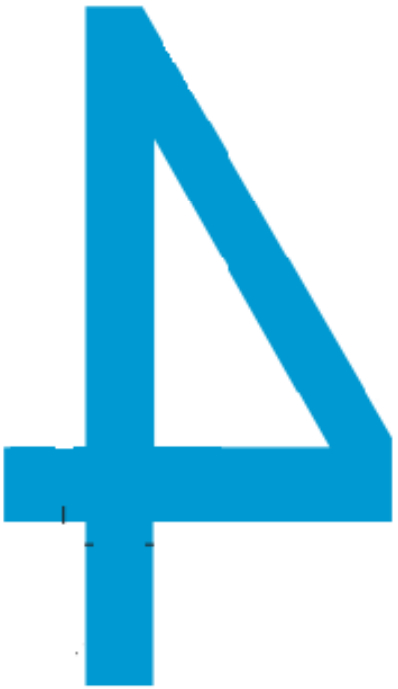

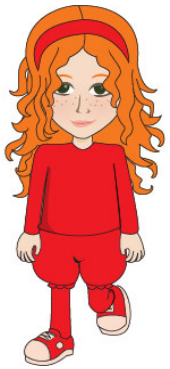

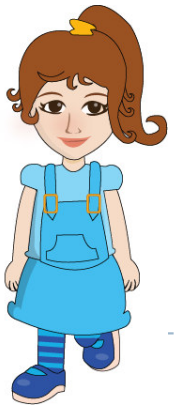

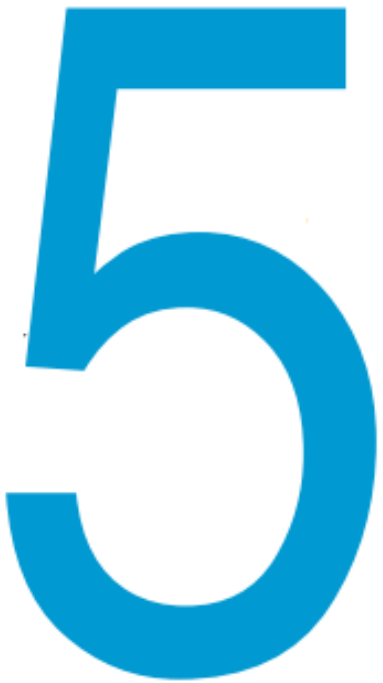

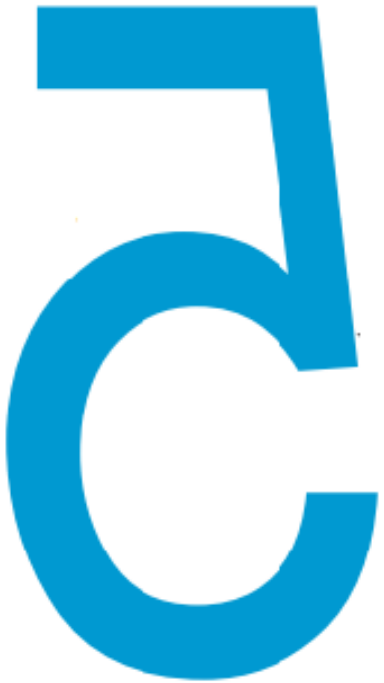

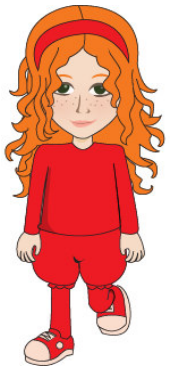

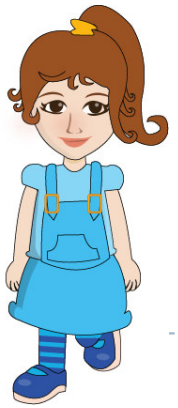

Која девојчица је правилно записала број?

Тачна решења

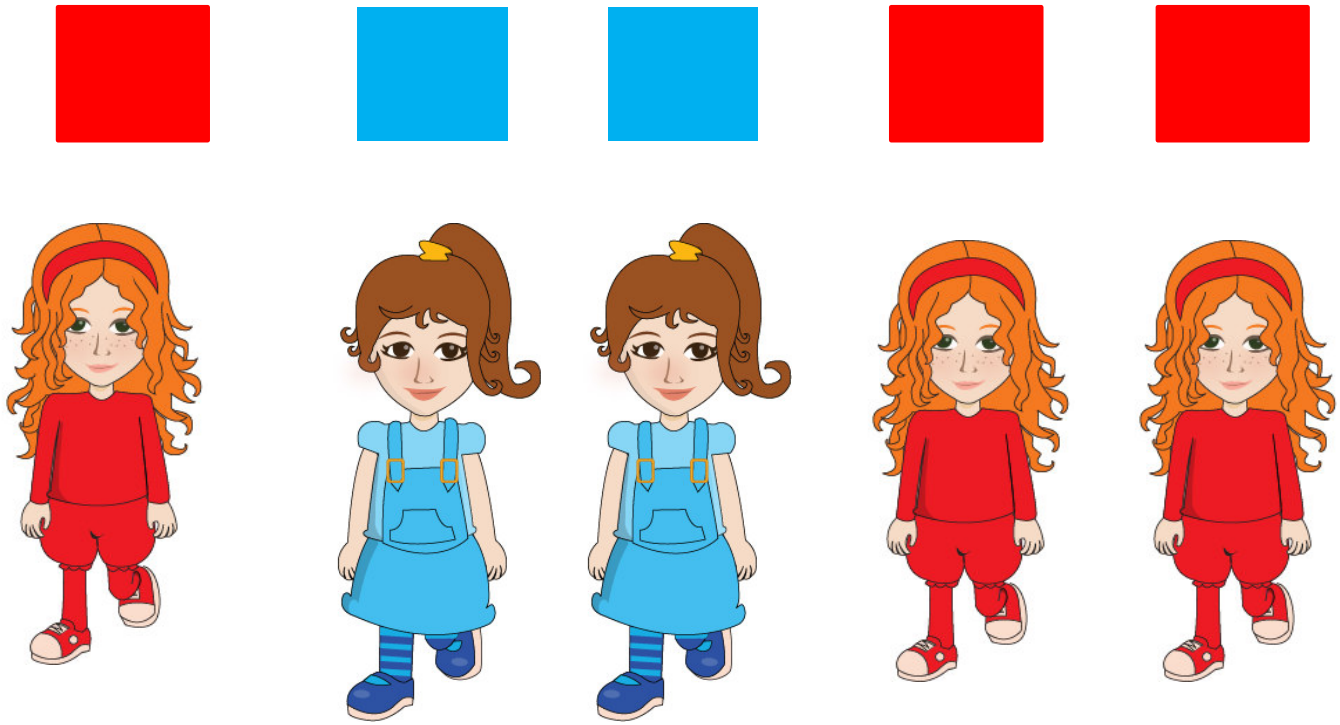

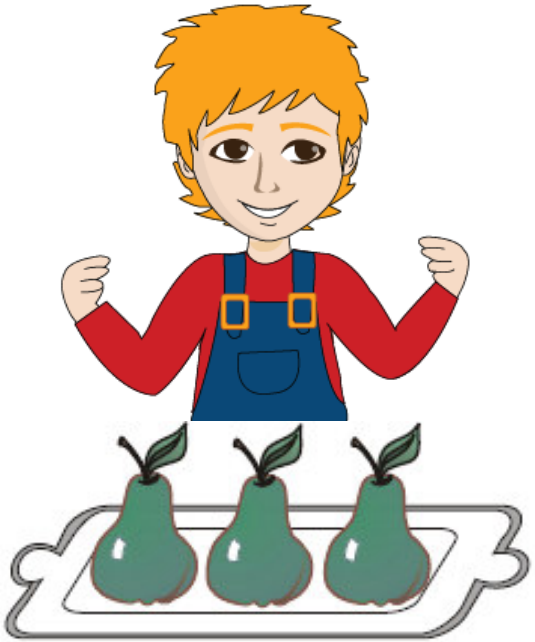

1

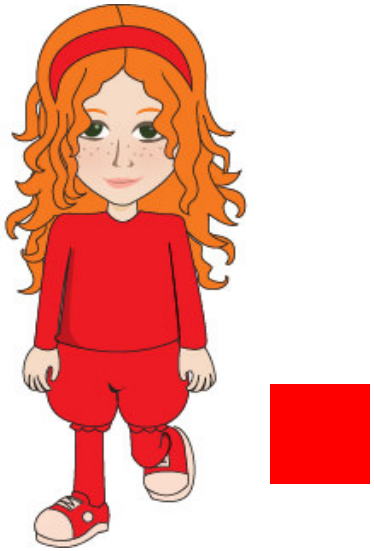

2

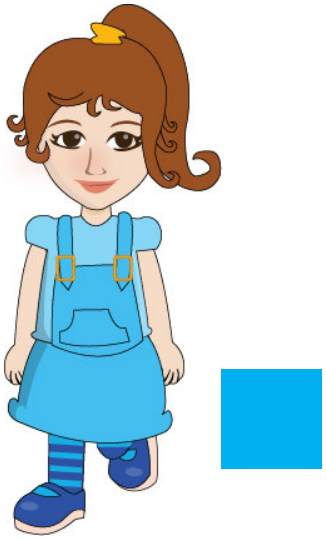

3

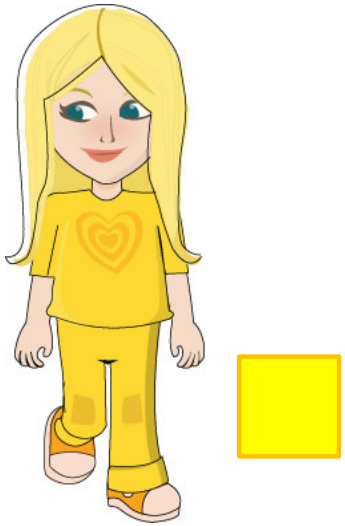

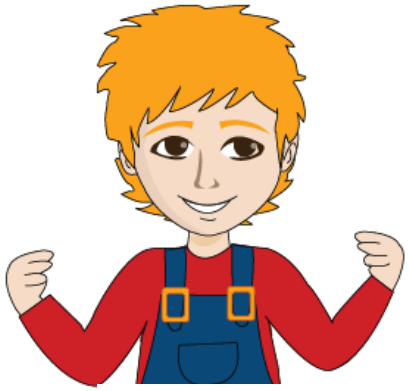

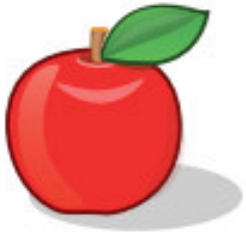

1

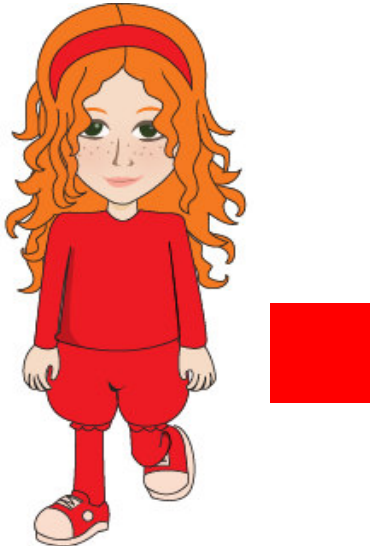

2

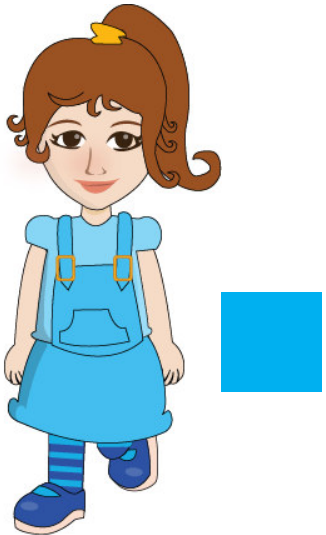

3

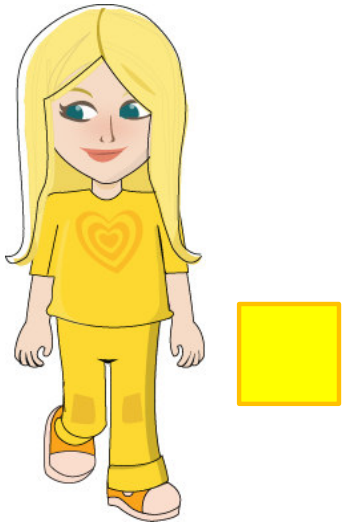

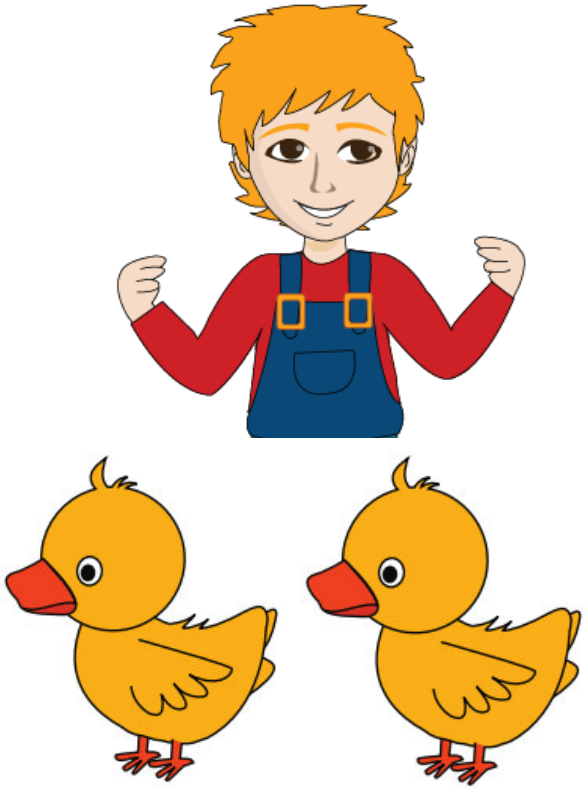

1

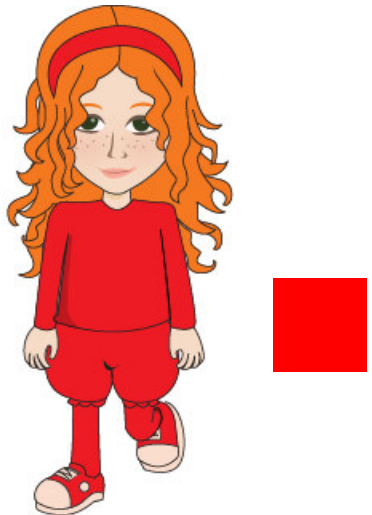

2

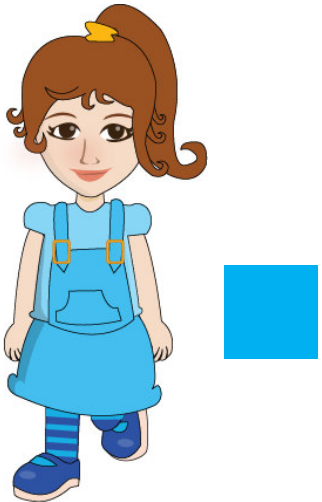

3

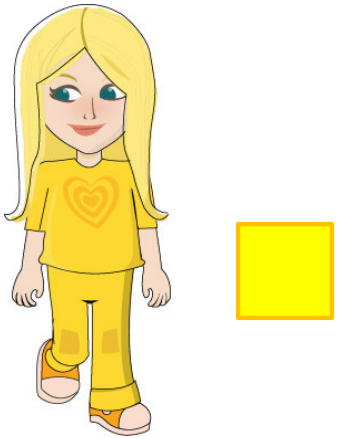

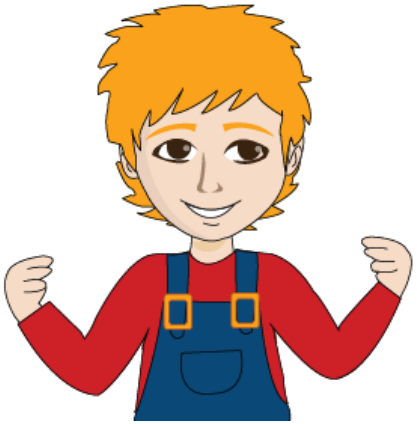

1

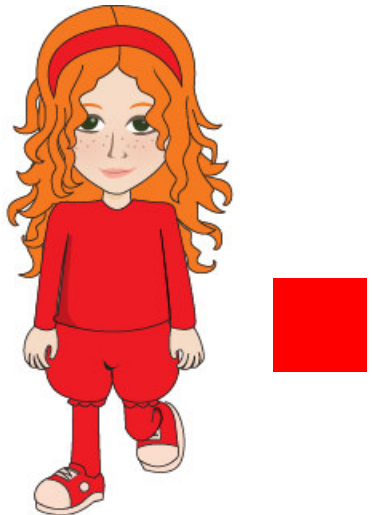

2

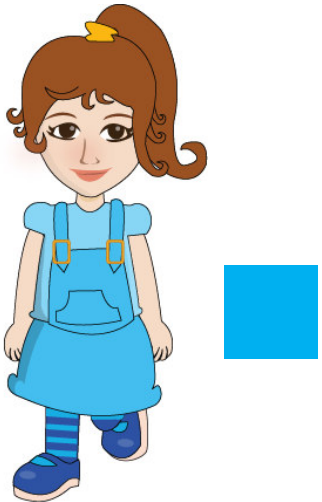

3

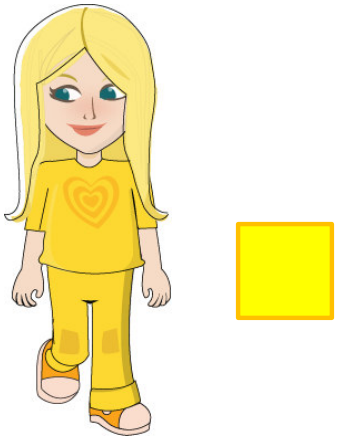

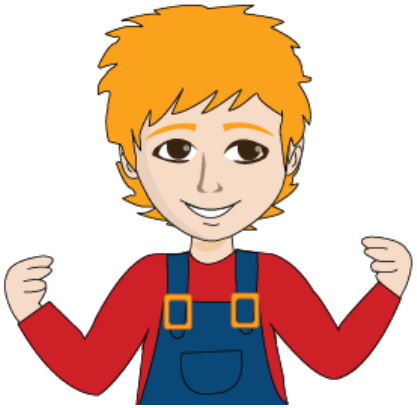

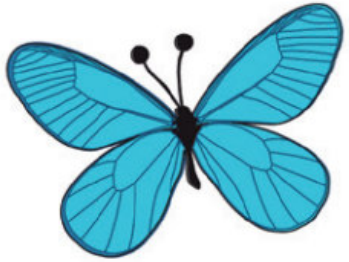

1

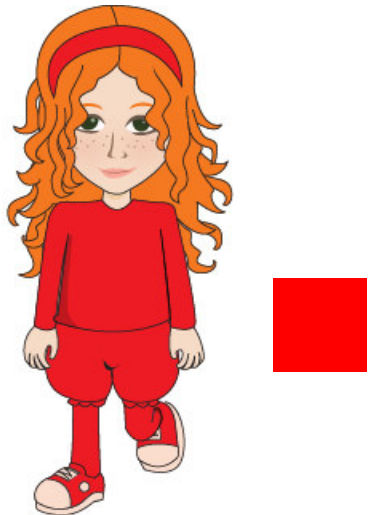

2

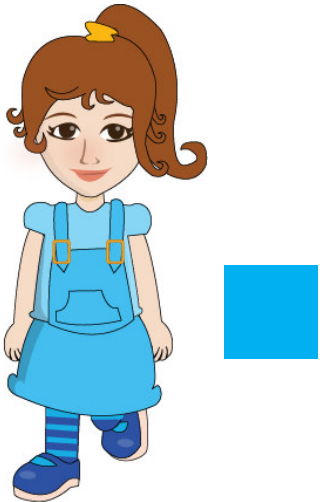

3

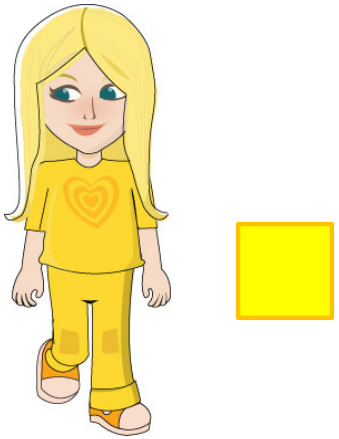

Тачна решења

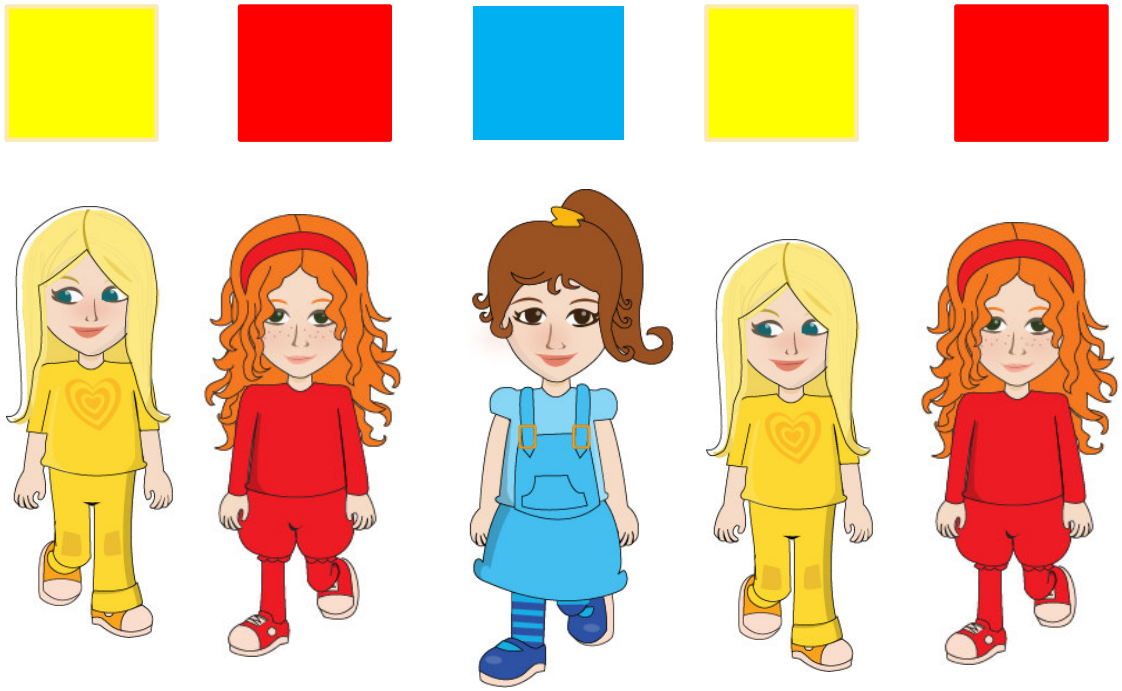

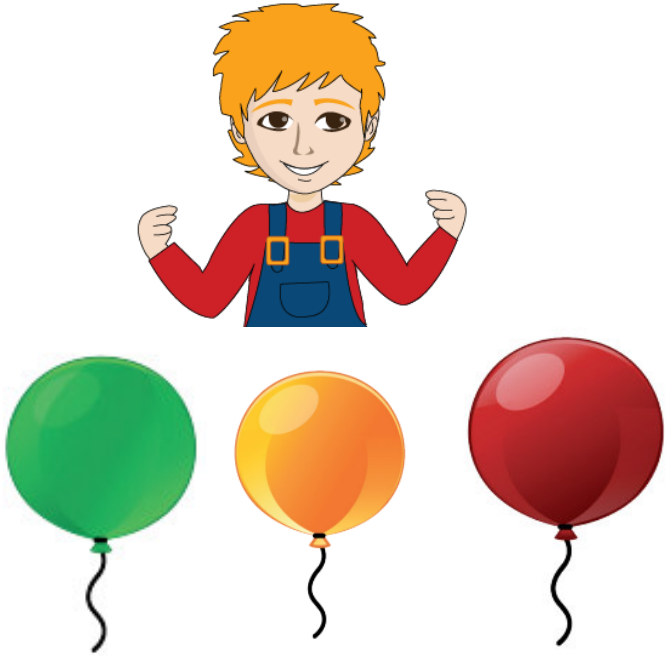

3

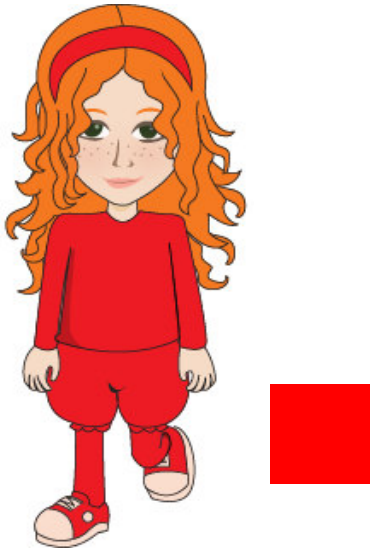

4

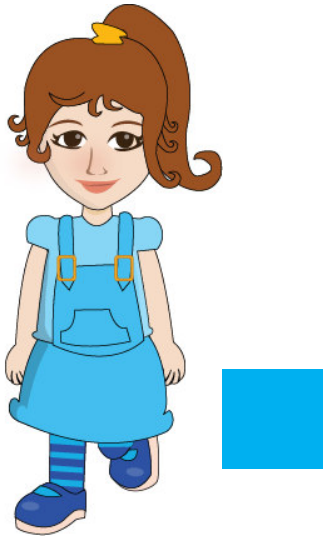

5

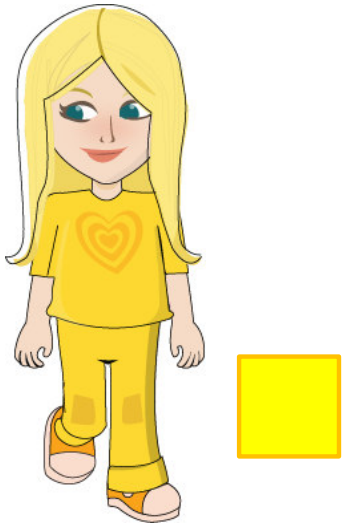

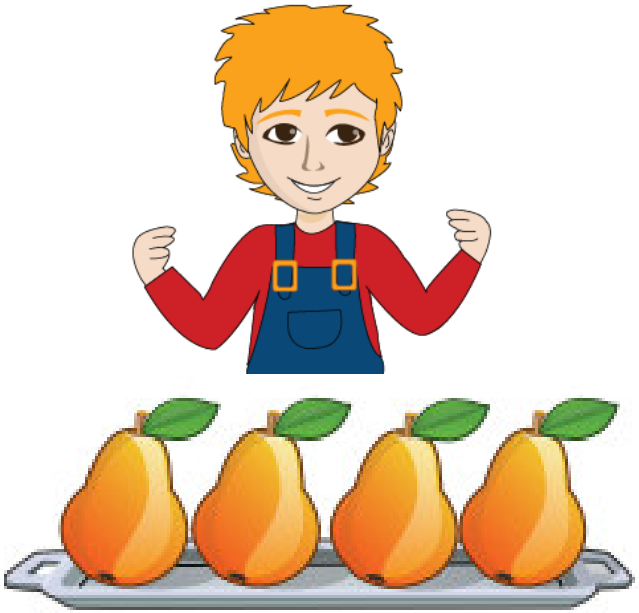

3

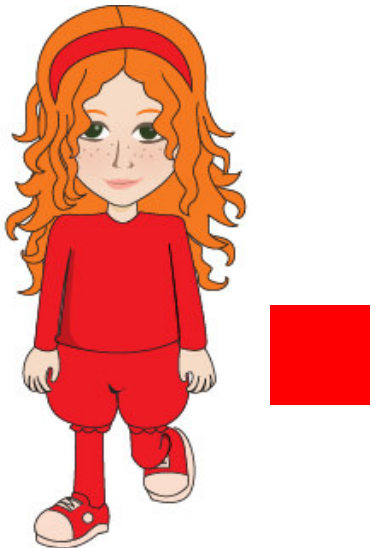

4

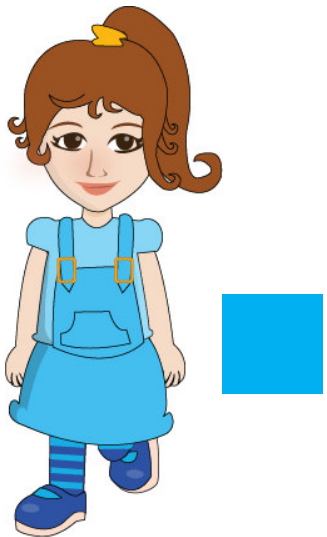

5

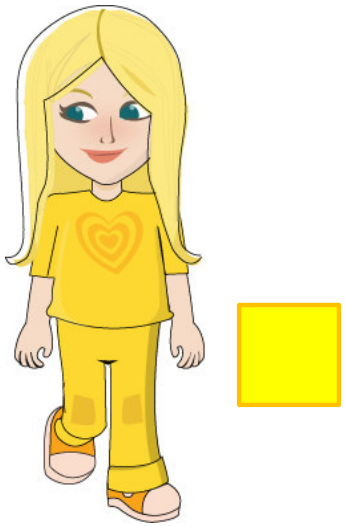

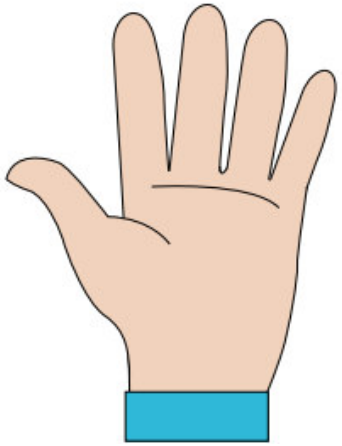

3

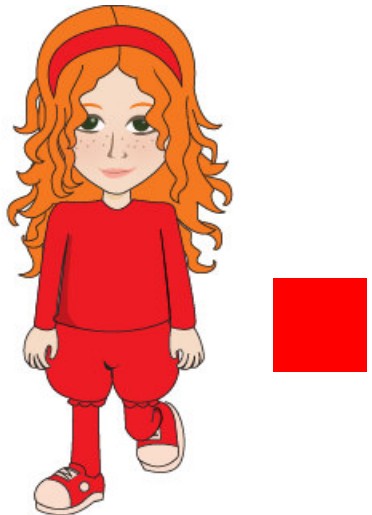

4

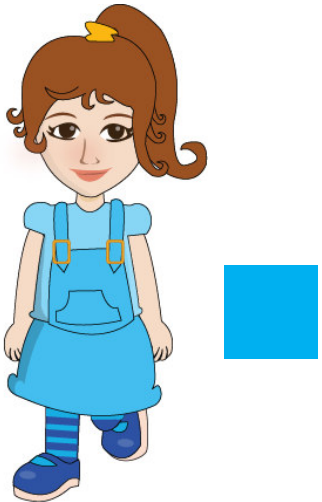

5

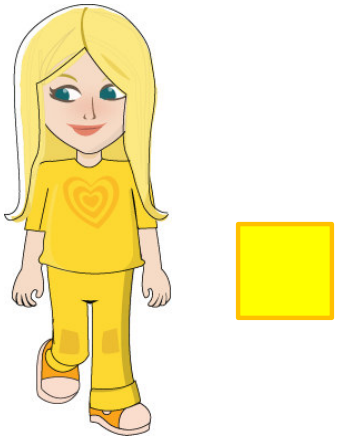

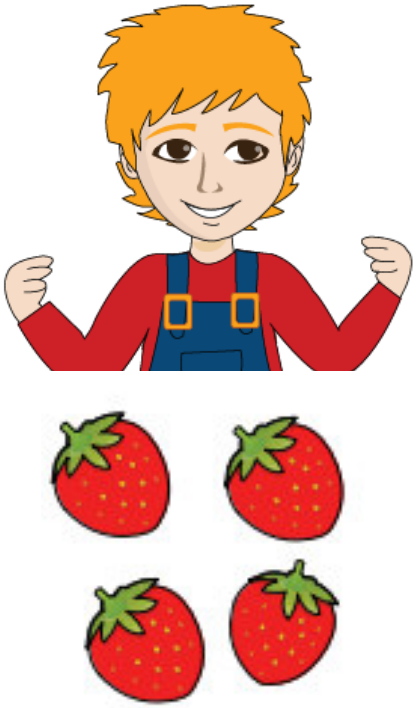

3

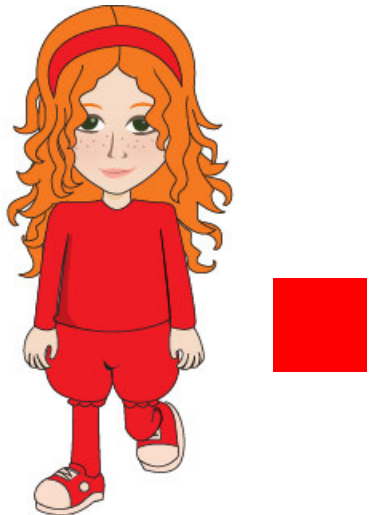

4

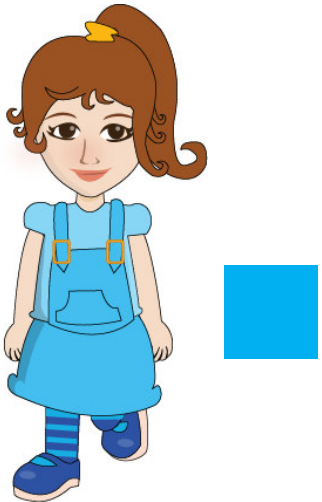

5

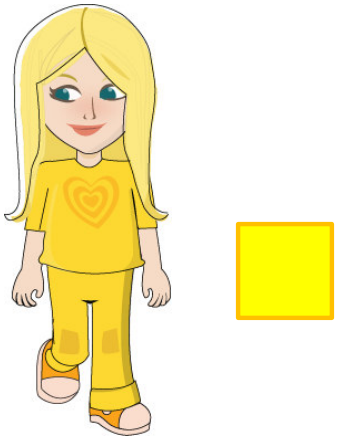

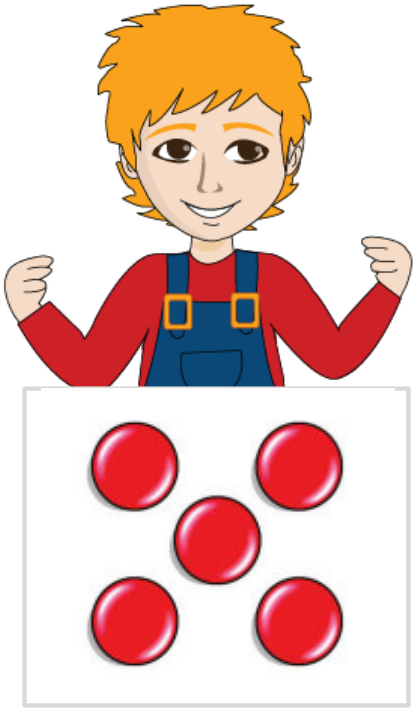

3

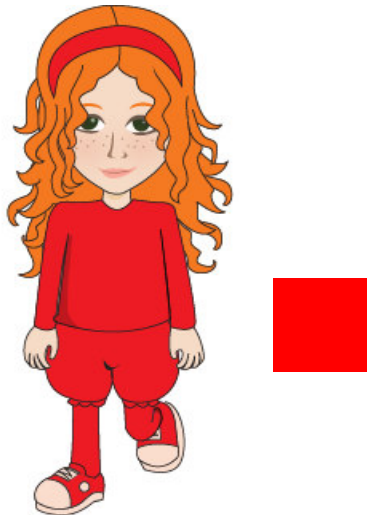

4

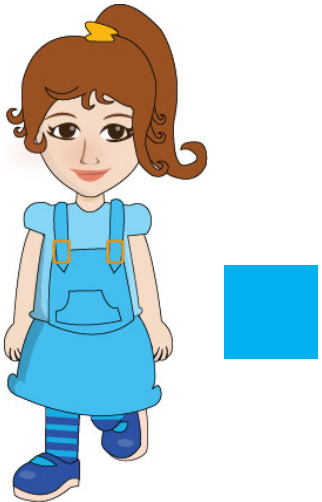

5

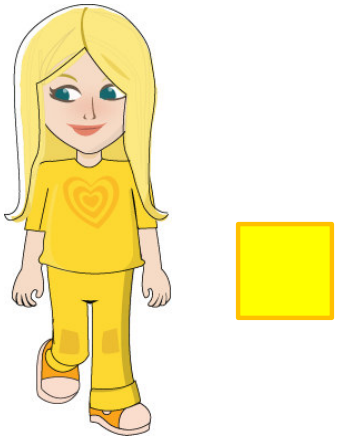

Тачна решења

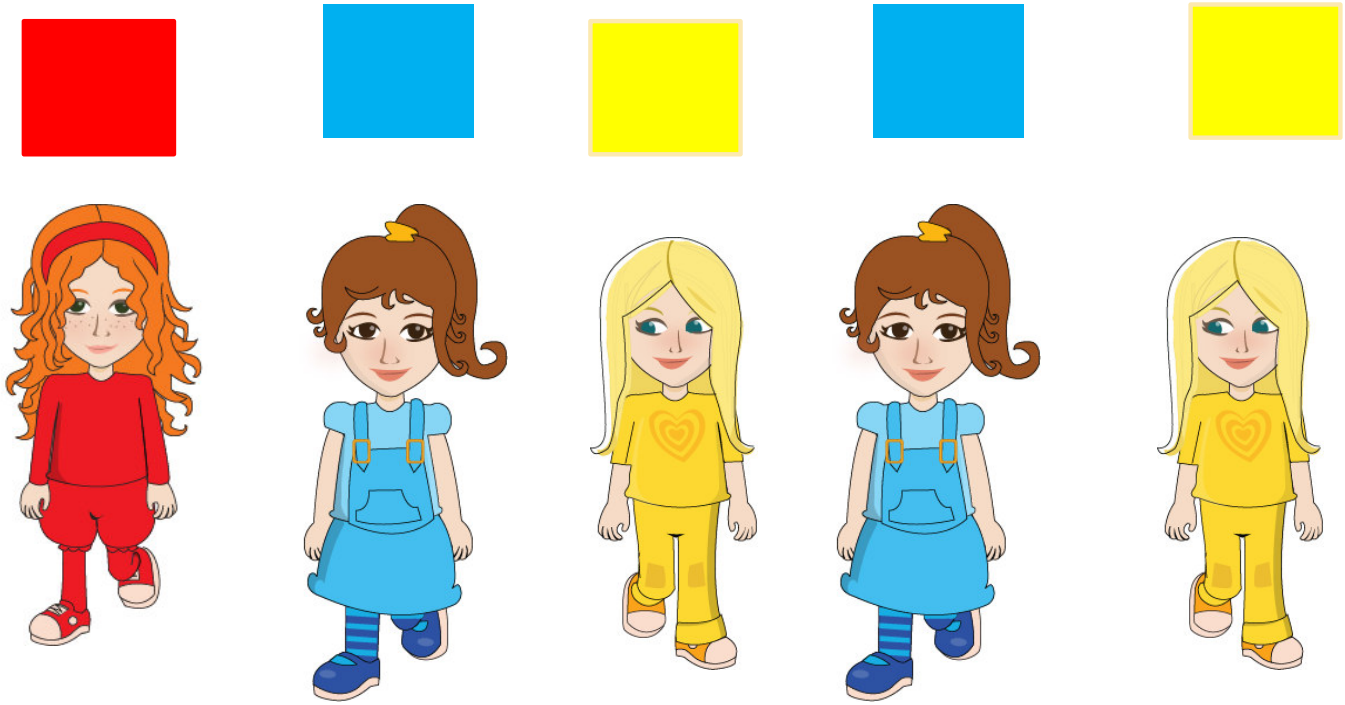

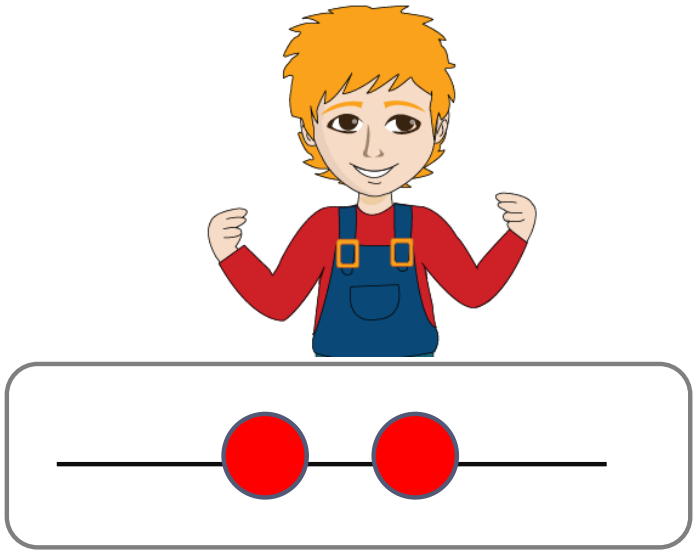

1 2 3

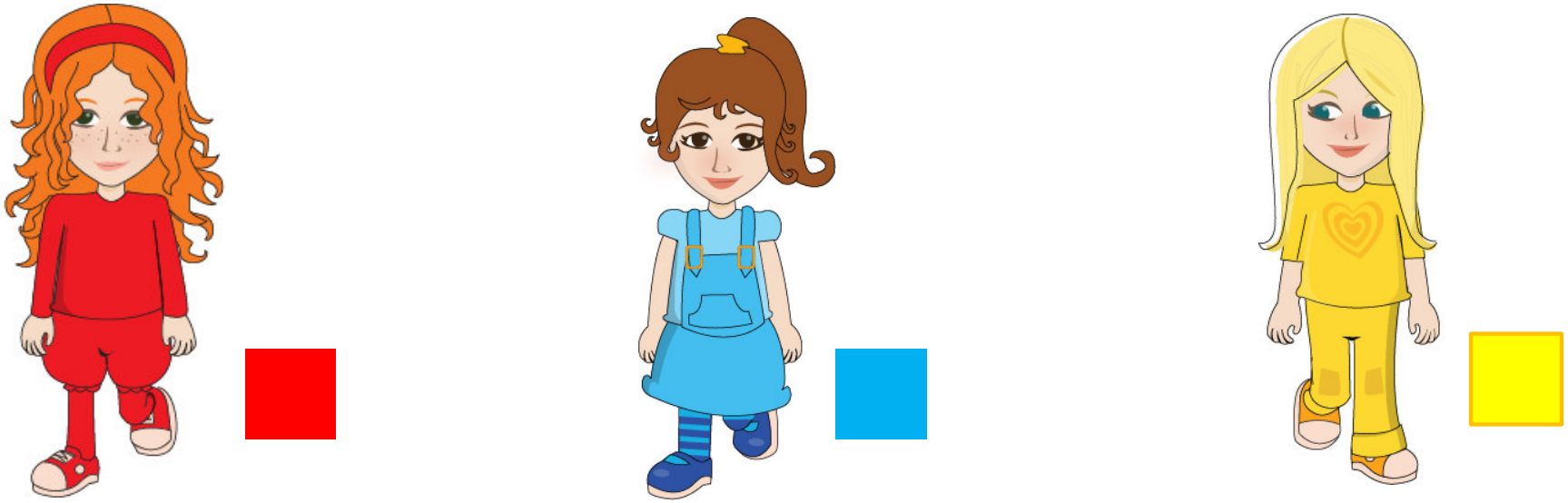

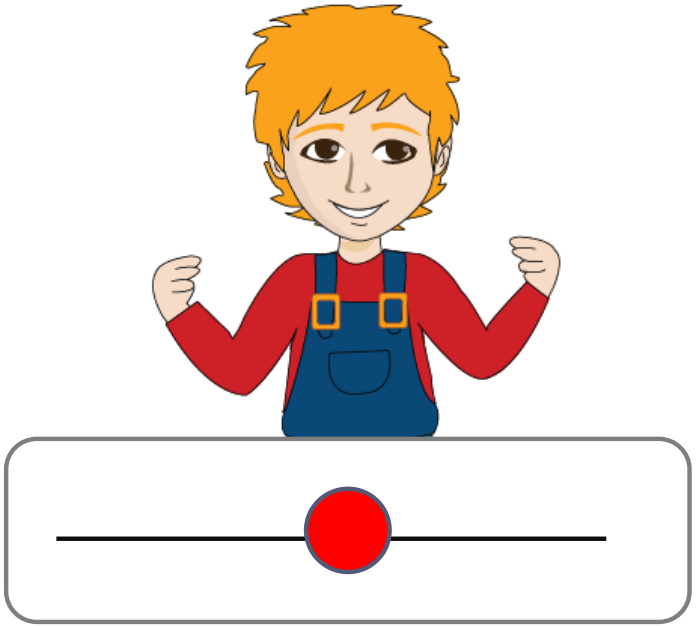

1

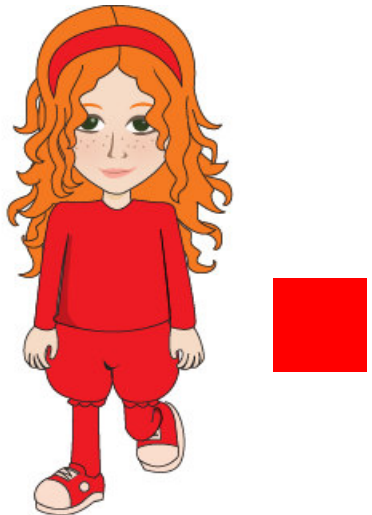

2

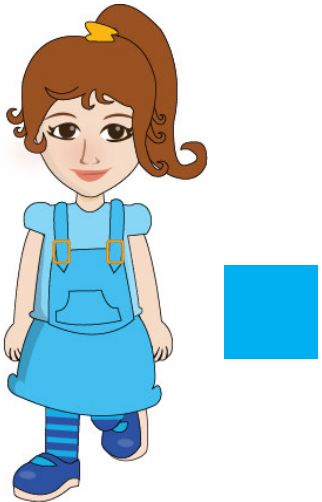

3

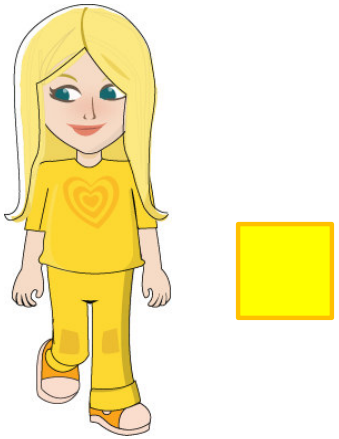

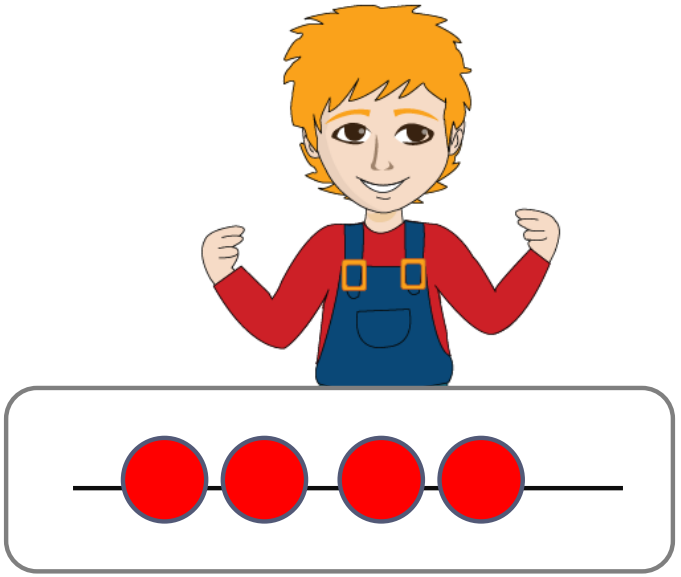

3 4 5

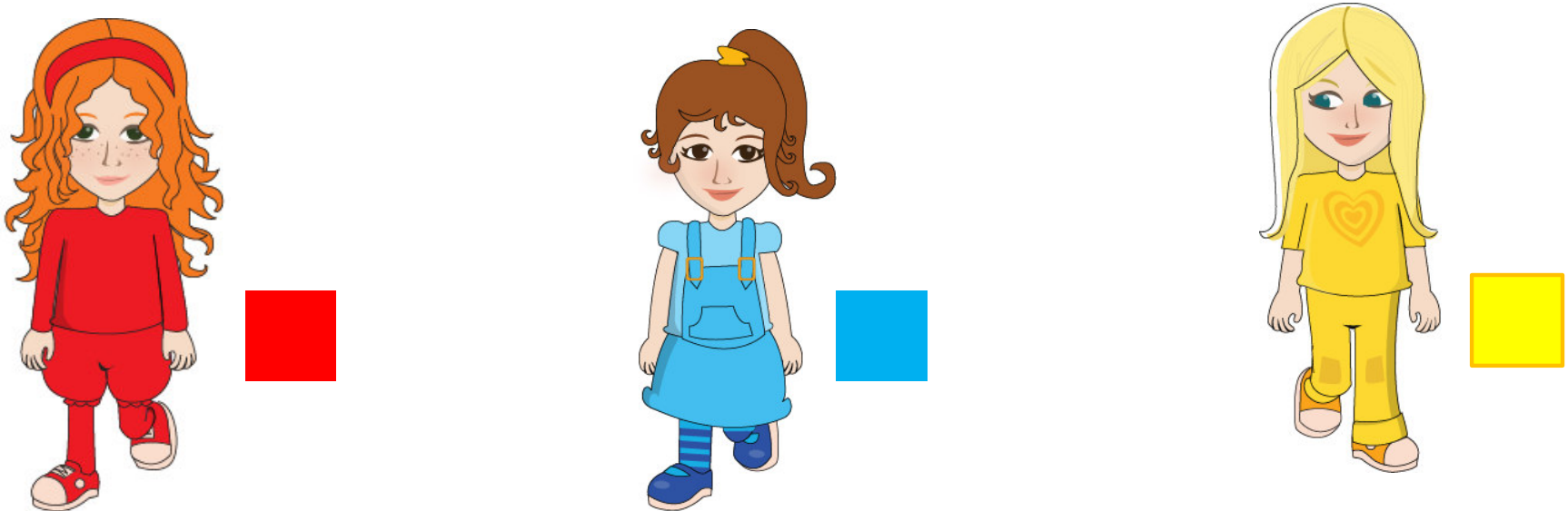

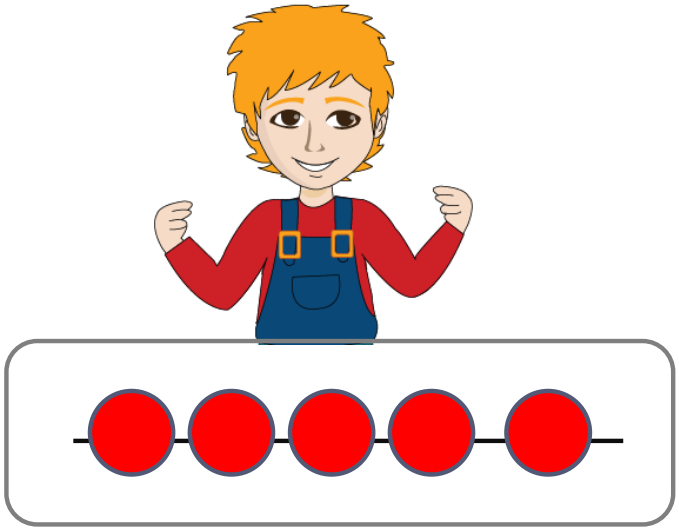

3 4 5

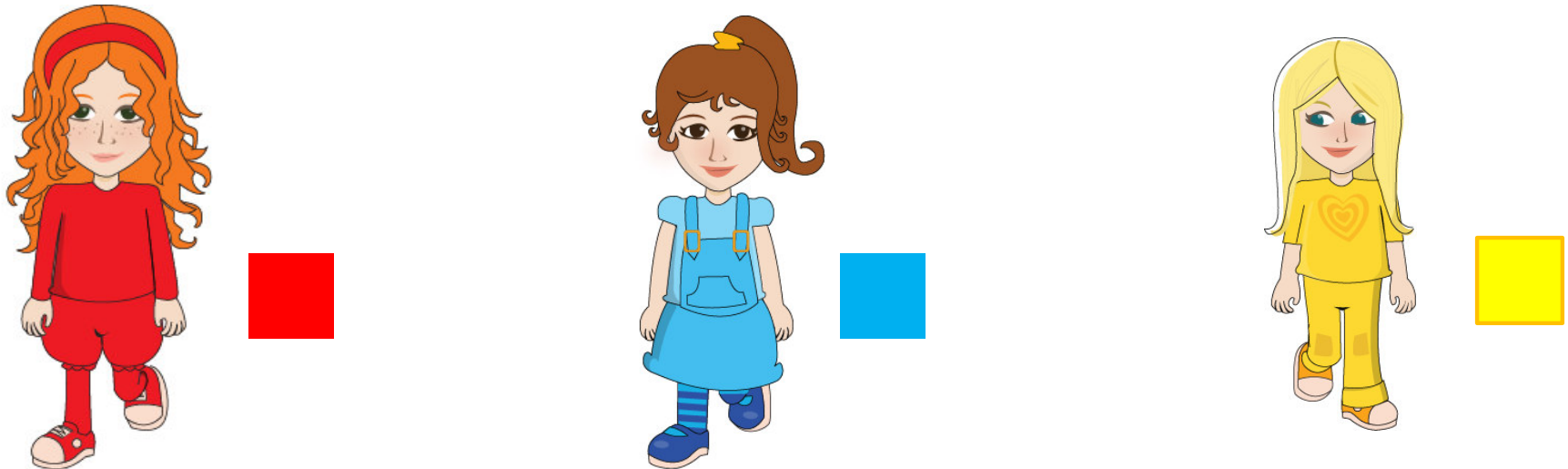

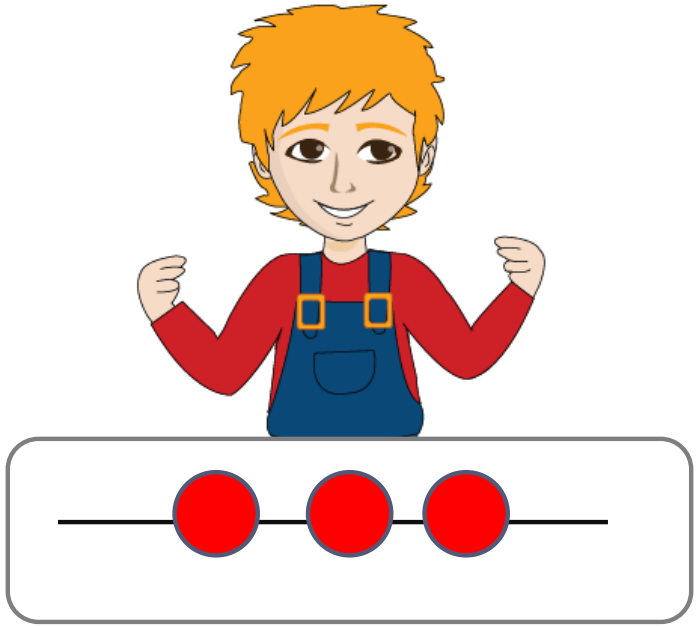

3

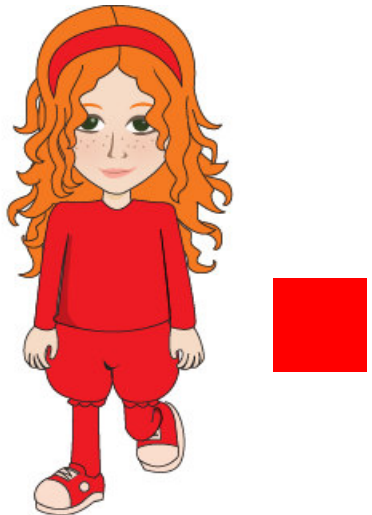

4

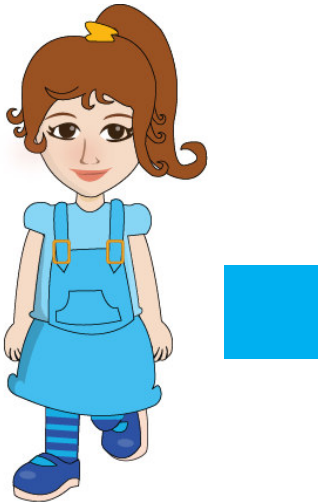

5

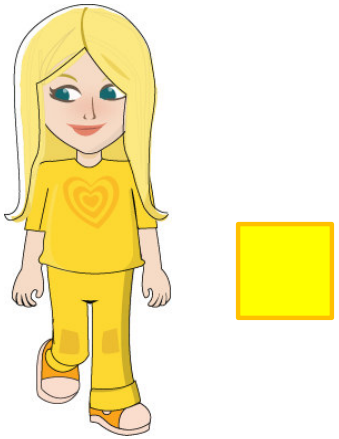

Тачна решења

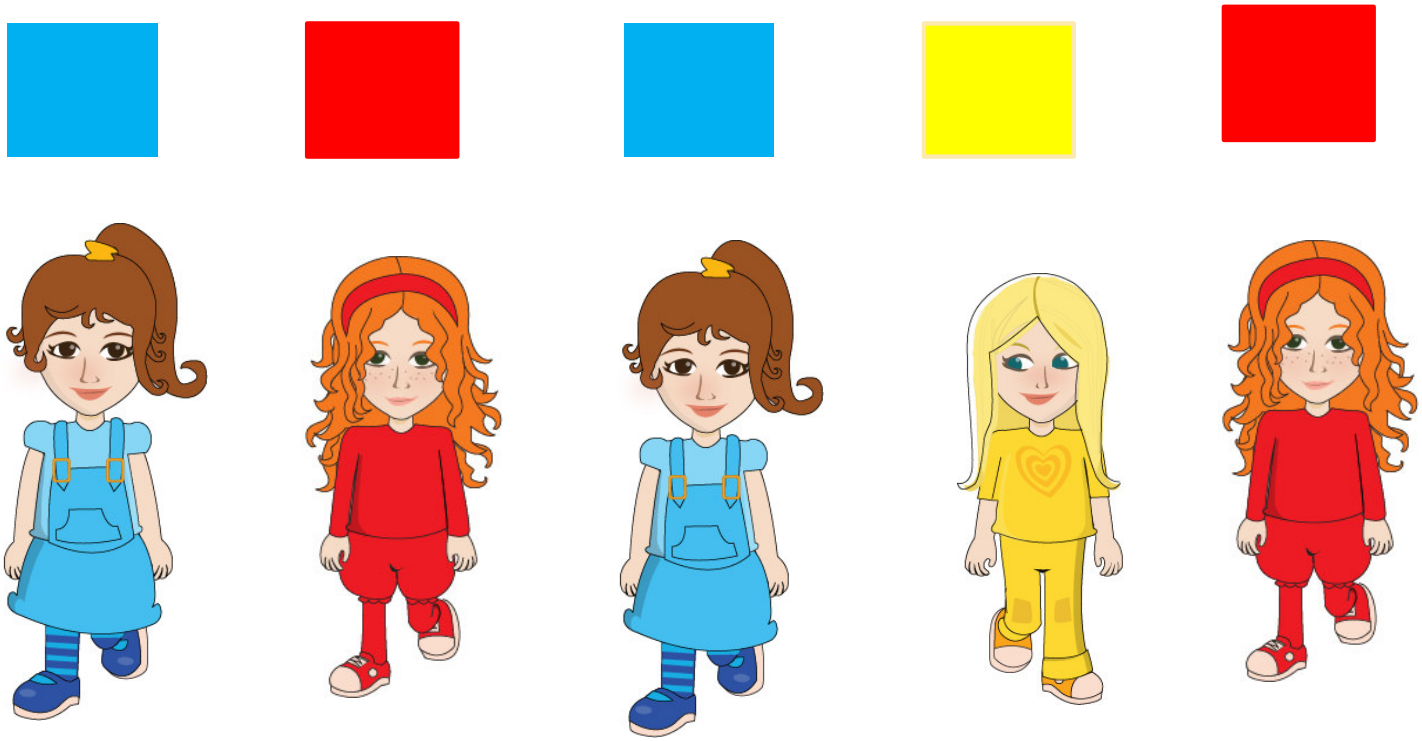

Реши задатке у радном листу!

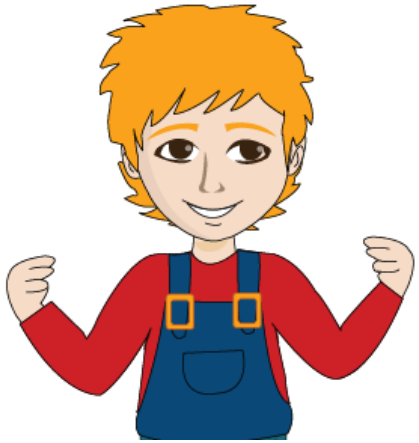